UK Seas and Rivers

I can name and locate the main rivers and seas of the UK.

I can identify rivers and seas using an atlas or map.

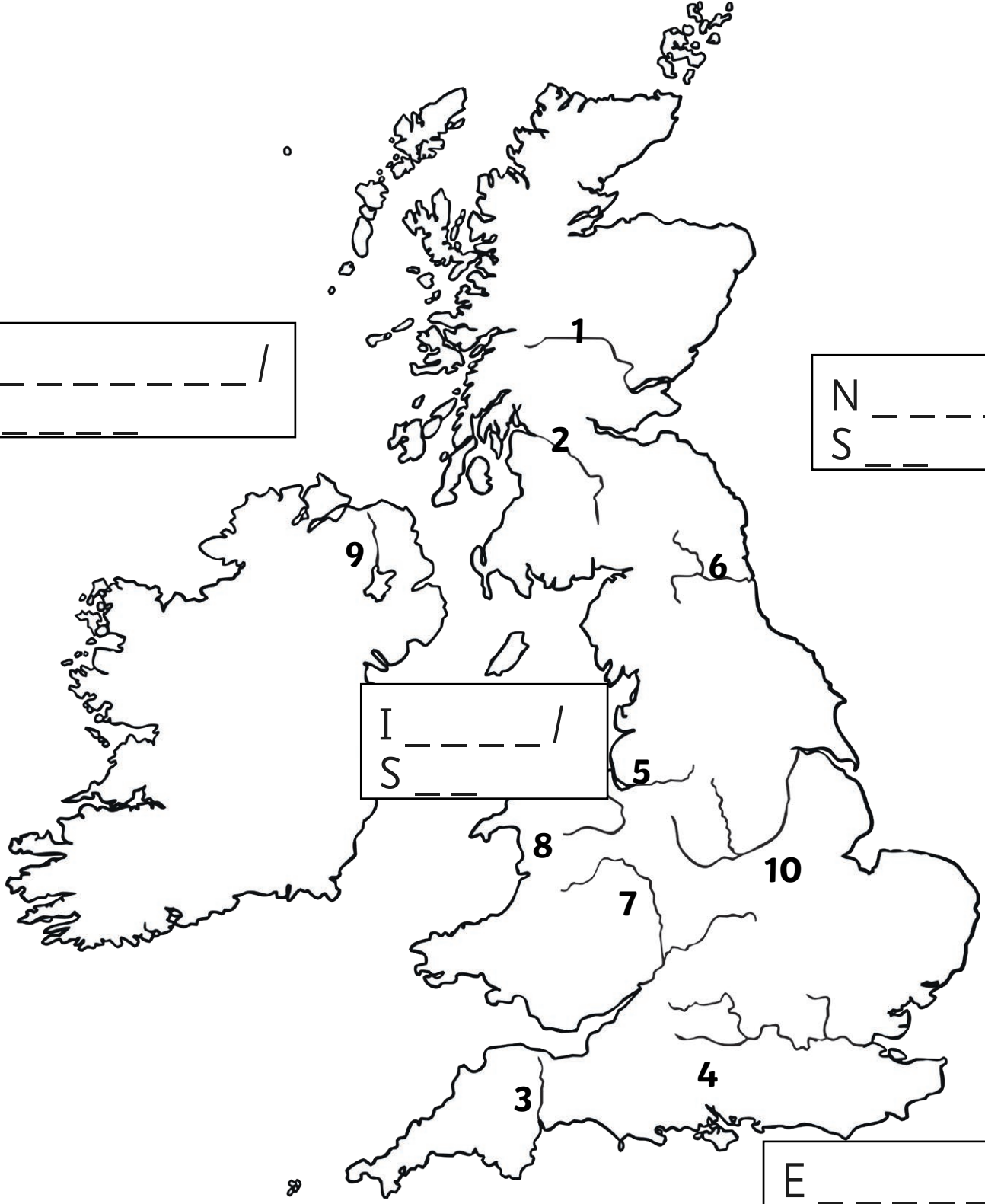

Complete the labels to show each of the seas around the UK.

A _ _ _ _ _ _ _ _ /
O _ _ _ _

N _ _ _ _ /
S _ _

I _ _ _ _ /
S _ _

E _ _ _ _ _ _ /
C _ _ _ _ _ _

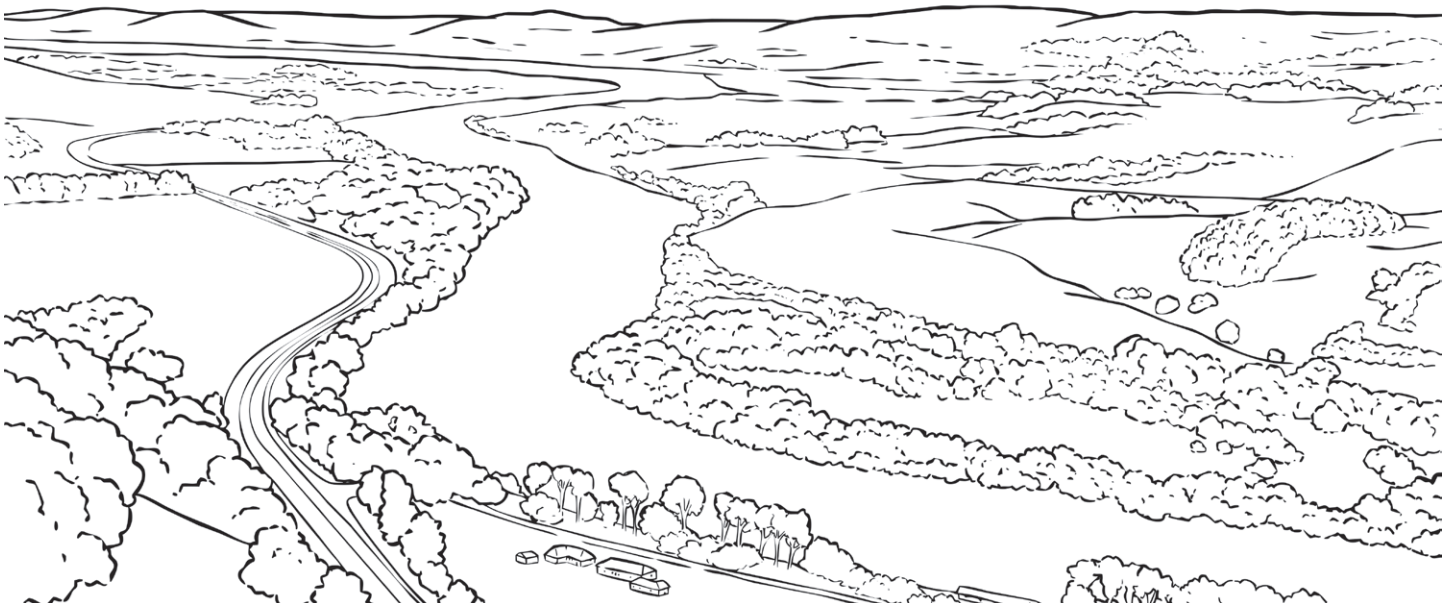

Fill in the table below to show where each of these rivers are in the UK.

Number on map	Name of river
	Thames
	Severn
	Trent
	Tay
	Bann
	Tyne
	Clyde
	Dee
	Mersey
	Exe

UK Seas and Rivers

I can name and locate the main rivers and seas of the UK.

I can identify rivers and seas using an atlas or map.

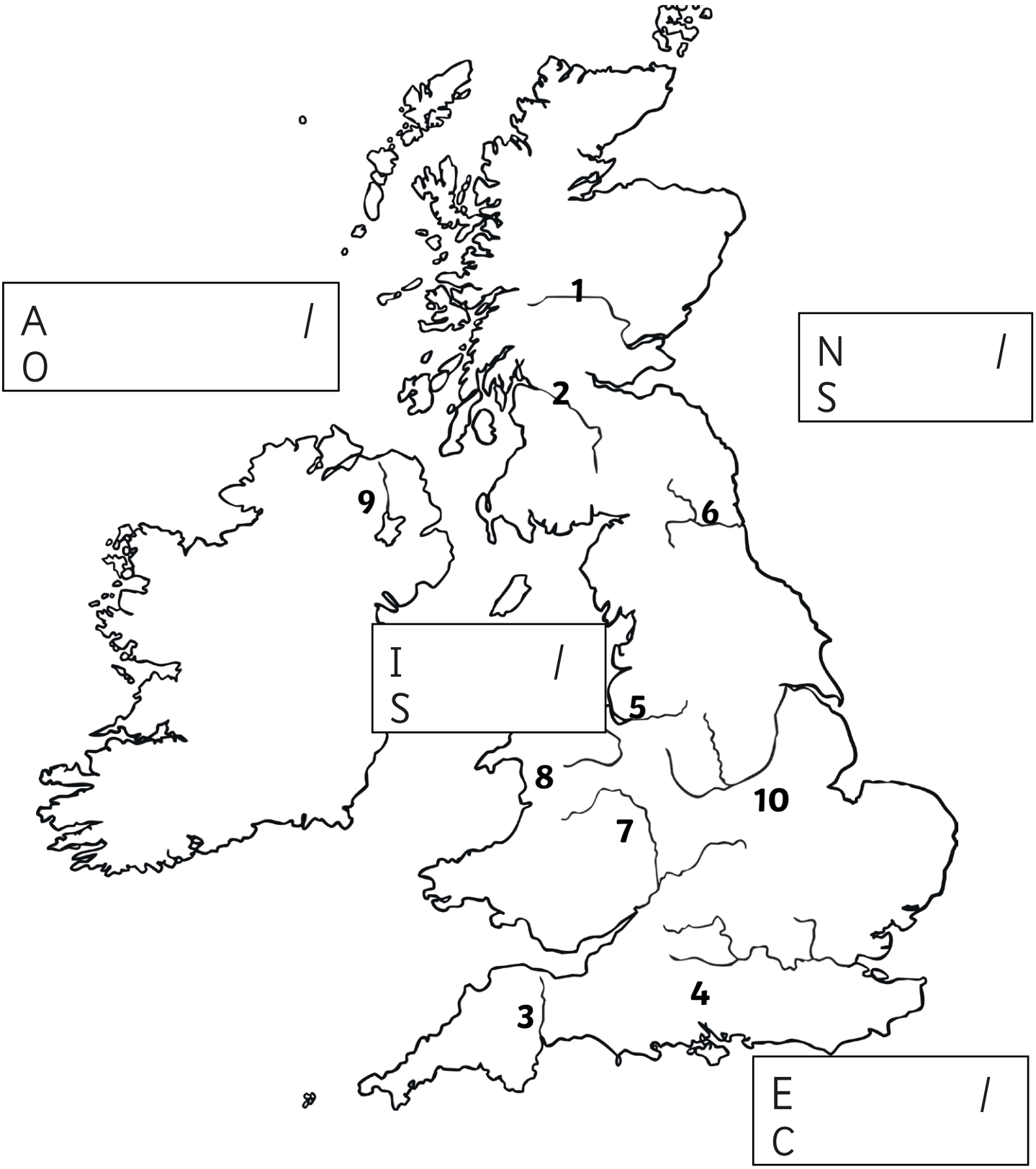

Complete the labels to show each of the seas around the UK.

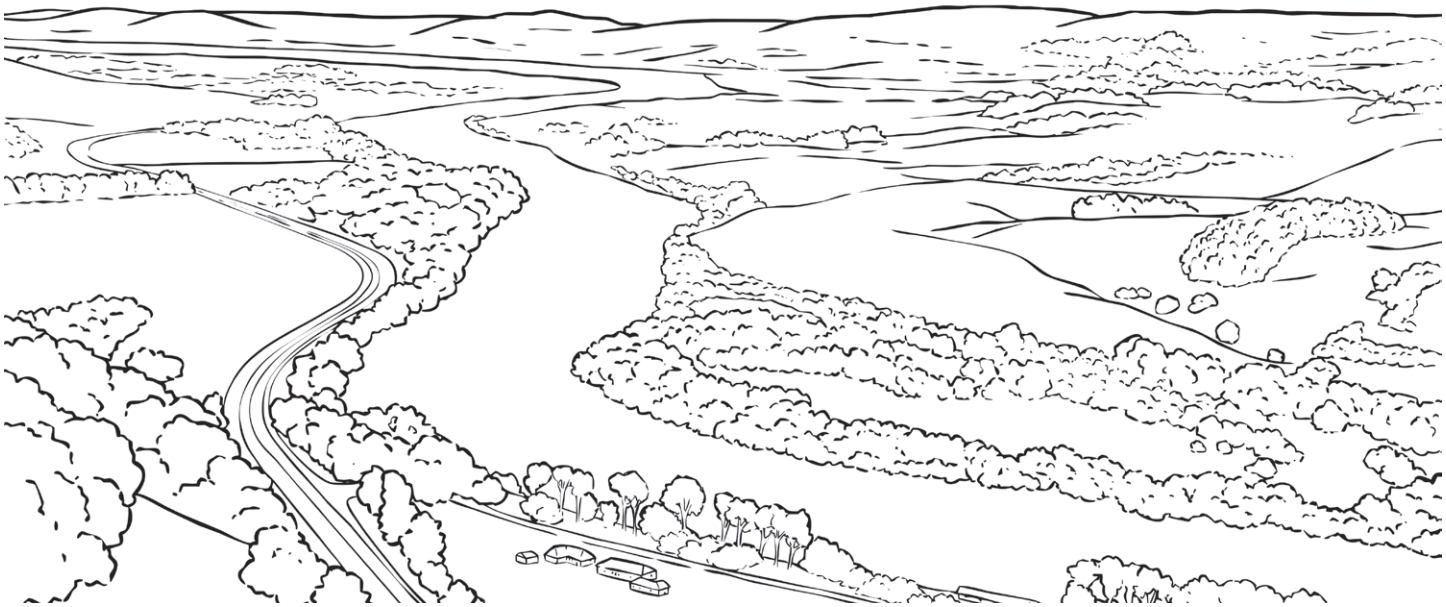

Fill in the table below to show where each of these rivers are in the UK, and the sea that each one flows into.

Number on map	Name of river	Sea it flows into
	Thames	
	Severn	
	Trent	
	Tay	
	Bann	
	Tyne	
	Clyde	
	Dee	
	Mersey	
	Exe	

UK Seas and Rivers

I can name and locate the main rivers and seas of the UK.

I can identify rivers and seas using an atlas or map.

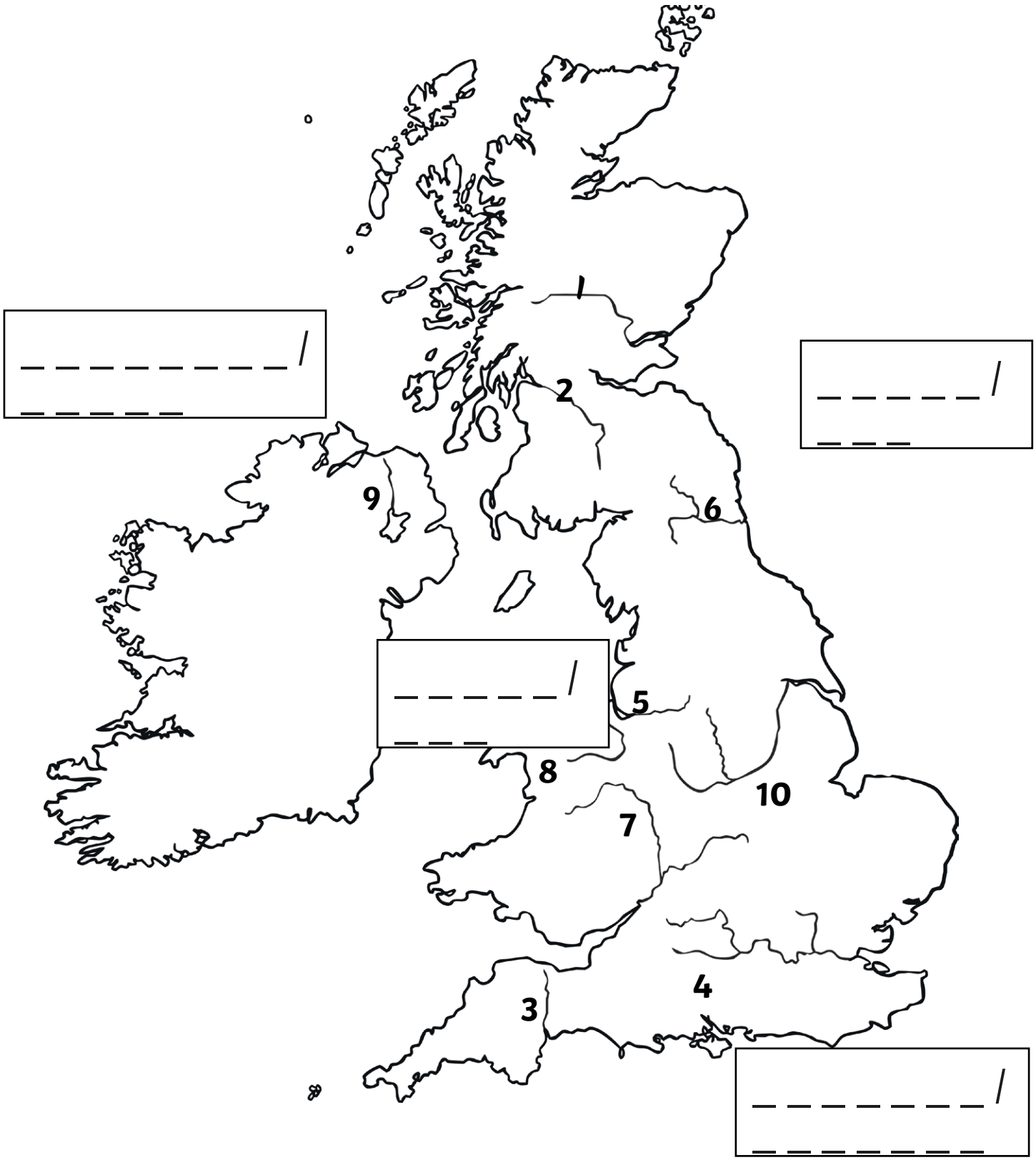

Complete the labels to show each of the seas around the UK.

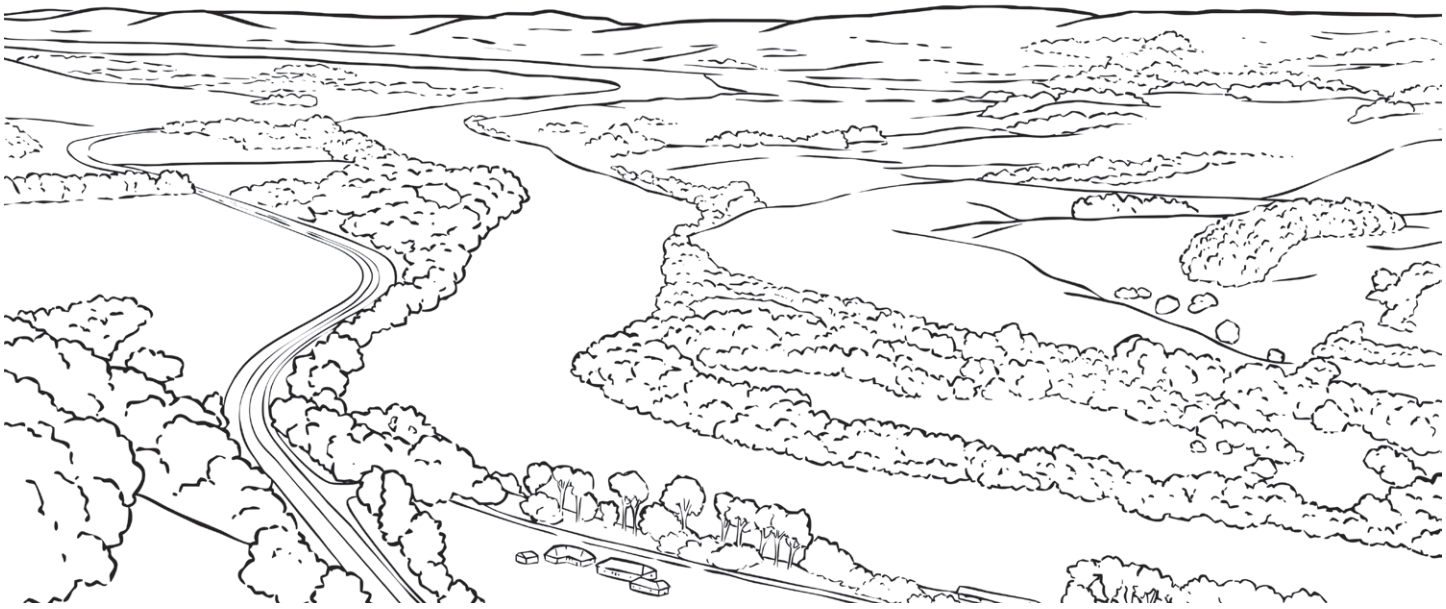

Fill in the table below to show where each of these rivers are in the UK, and the sea that each one flows into.

Number on map	Name of river	Sea it flows into
1		
2		
3		
4		
5		
6		
7		
8		
9		
10		

UK Seas and Rivers **Answers**

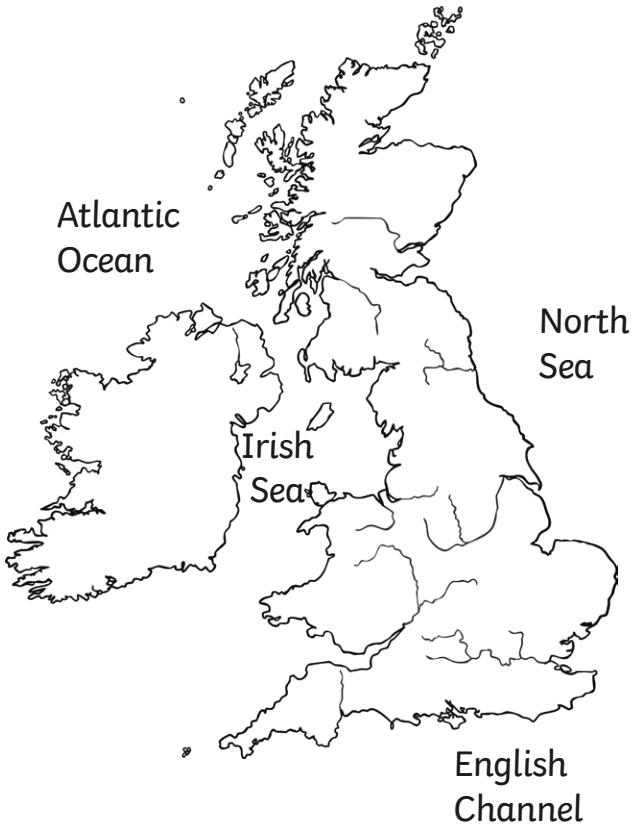

Number on map	Name of river ★
4	Thames
7	Severn
10	Trent
1	Tay
9	Bann
6	Tyne
2	Clyde
8	Dee
5	Mersey
3	Exe

Number on map	Name of river	Sea it flows into ★★
4	Thames	*North Sea*
7	Severn	*Atlantic Ocean*
10	Trent	*North Sea*
1	Tay	*North Sea*
9	Bann	*Atlantic Ocean*
6	Tyne	*North Sea*
2	Clyde	*Irish Sea*
8	Dee	*Irish Sea*
5	Mersey	*Irish Sea*
3	Exe	*English Channel*

Number on map	Name of river	Sea it flows into ★★★
1	*Tay*	*North Sea*
2	*Clyde*	*Irish Sea*
3	*Exe*	*English Channel*
4	*Thames*	*North Sea*
5	*Mersey*	*Irish Sea*
6	*Tyne*	*North Sea*
7	*Severn*	*Atlantic Ocean*
8	*Dee*	*Irish Sea*
9	*Bann*	*Atlantic Ocean*
10	*Trent*	*North Sea*